Extended Challenge 1

Here are the scores at the end of Sports Day:

Red Team – 43 points	**Blue** Team - 29 points
Green Team – 36 points	**Yellow** Team – 22 points

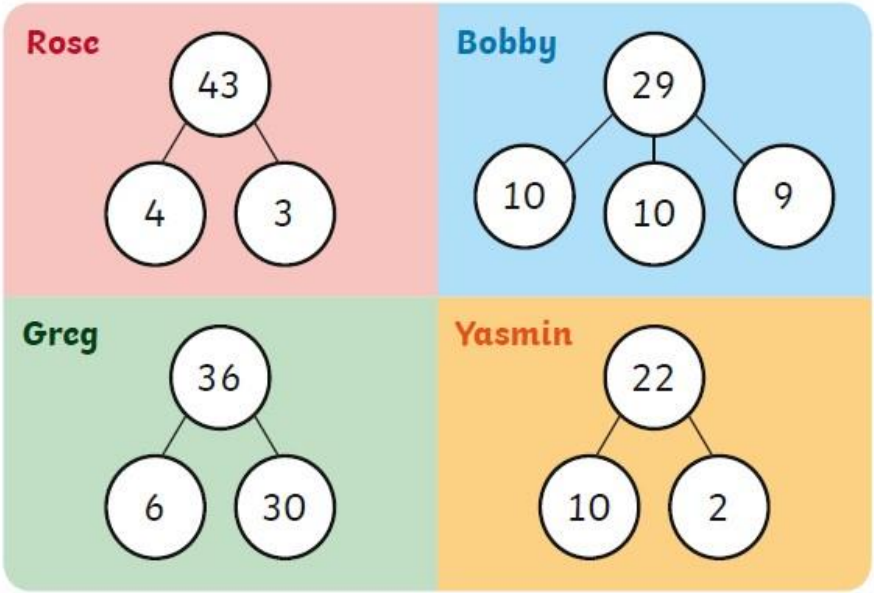

Children draw part-whole models of their team's score.

Are they correct? Tick the ones that are.

Draw your own part whole models for any which are wrong.

Extended Challenge 2

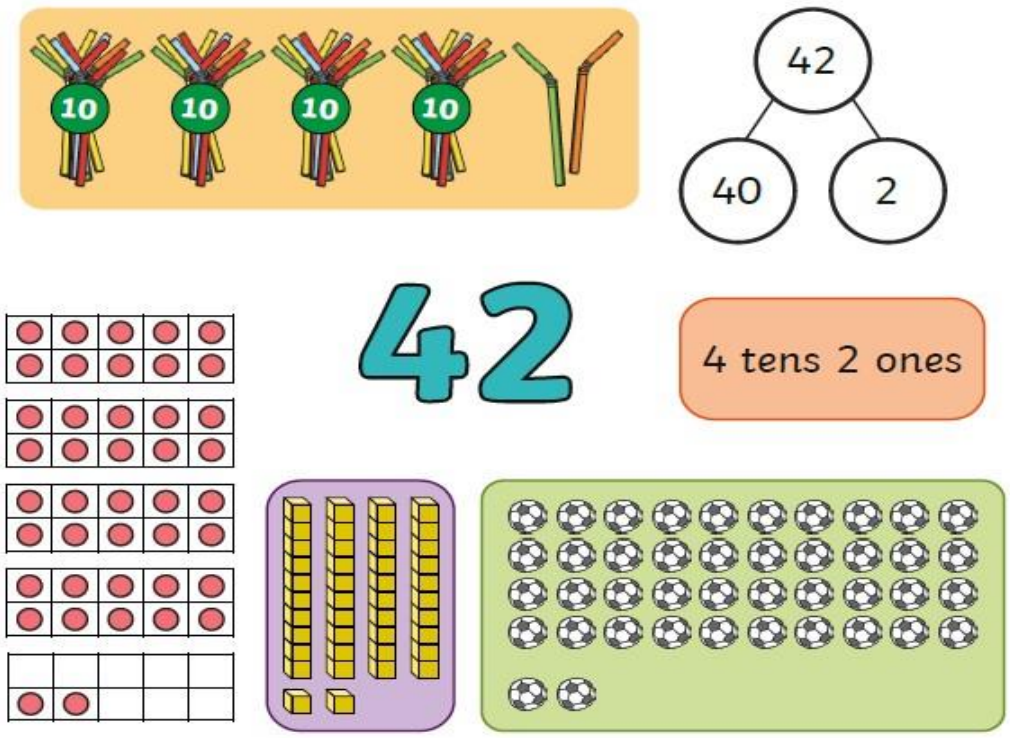

Here are different ways to show 42.

How many different ways can you represent **28**