Thursday 04.03.2021 Extended Challenge Represent numbers to 50

1.

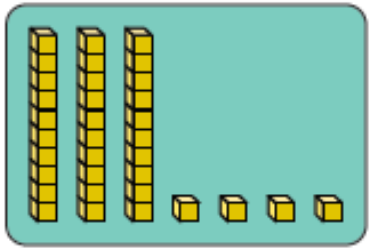

Represent Numbers to 50

Colour the matching amounts in the same colour.
One set has been done.

22

34

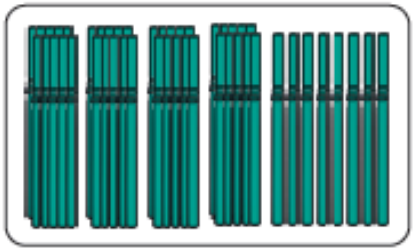

twenty-two

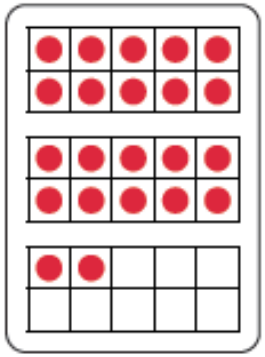

3 tens and 4 ones

4 tens and 8 ones

For each number, find a different way to show it.

2.

Represent Numbers to 50

Mo has been writing numbers in different ways. Tick if he is correct.

3 tens and 4 ones

43

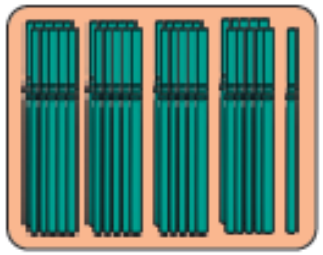

forty-one

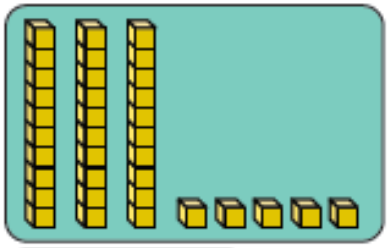

3 tens and 5 ones

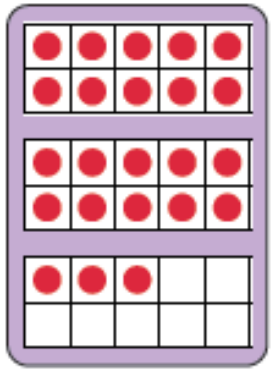

24

For the pairs you didn't tick, explain why they don't match.

3.

Represent Numbers to 50

For each clue, use the digits 4, 6 and 3 to make a 2-digit number less than 50.

Clue	Number
A number which has 3 ones	___ ___
A number which would fit between 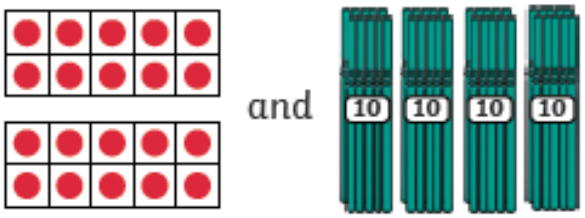	___ ___
A number greater than 40	___ ___
The largest number	___ ___
A number with this many tens: 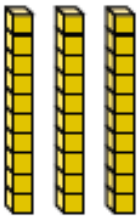	___ ___

Write your own clue and answer.