Thursday 04.03.2021 Challenge

Representing numbers to 50

1.

Complete the table.

Number	Tens and Ones	Ten Frame	Straws	Words
26	2 tens 6 ones			Twenty-six
	___ tens ___ ones		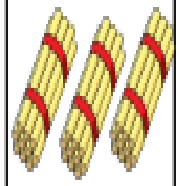	Thirty
	___ tens ___ ones	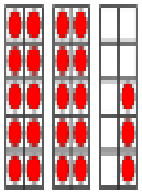		
	___ tens ___ ones			Seventeen

2.

How many different ways can you represent the following numbers?

- 34
- 28
- 40
- 16

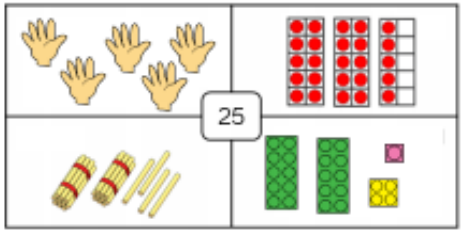

Here is an example for 25

3.

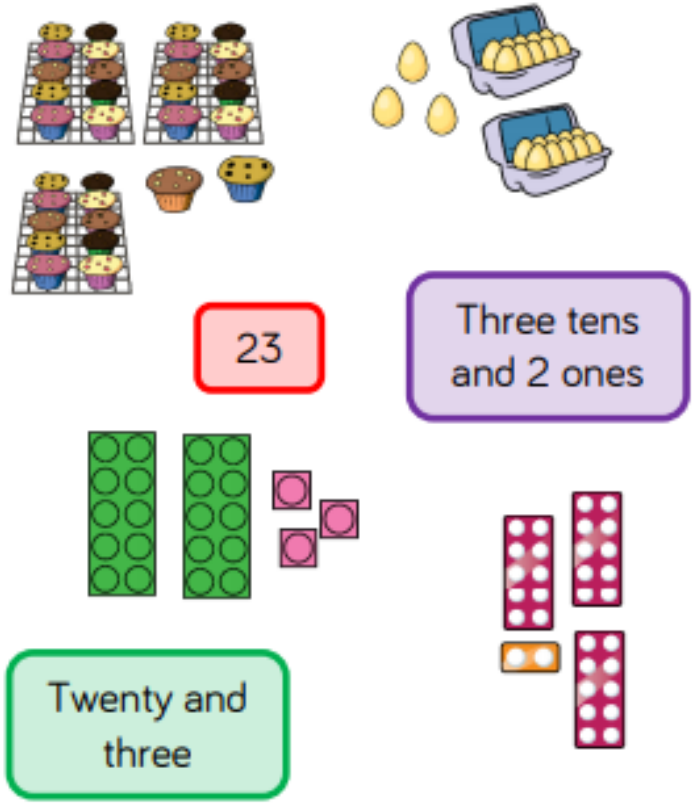

Sort the representations in to two groups.

Explain how you have sorted them.

Can you add your own representations?

4.

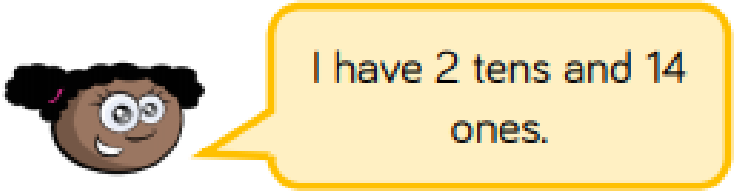

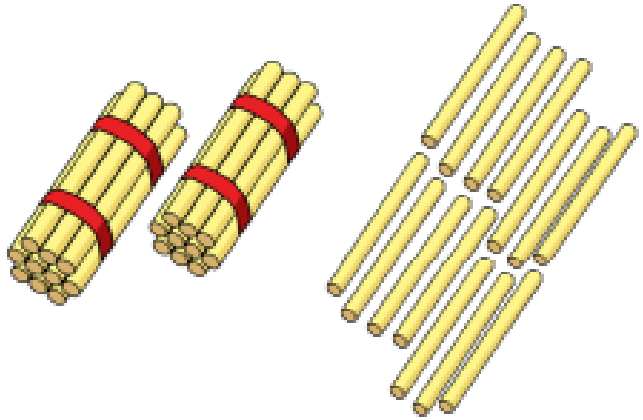

Whitney says,

How many straws does Whitney have?